Name _____

Class _____

**3rd Grade Music**
**1st Quarter Practice Test — Version 2**

| Complete the following chart about notes and rests. | | |
|---|---|---|
| | NAME | COUNTS |
| 1. 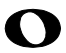 | | |
| 2. 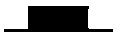 | | |
| 3. 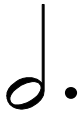 | | |
| 4. 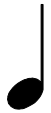 | | |
| 5. 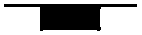 | | |
| 6. 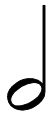 | | |
| 7. 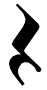 | | |

**WORD LIST**

**Half note**
**Half note dot**
**Half rest**
**Quarter note**
**Quarter rest**
**Whole note**
**Whole rest**