Name _____

Class _____

3rd Grade Music
1st Quarter Practice Test — Version 2

Complete the following chart about notes and rests.

	NAME	COUNTS
1. 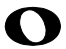	whole note	4
2. 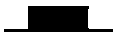	half rest	2
3. 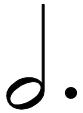	half note dot	3
4. 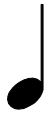	quarter note	1
5. 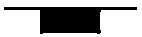	whole rest	4
6. 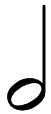	half note	2
7. 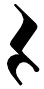	quarter rest	1

WORD LIST

Half note
Half note dot
Half rest
Quarter note
Quarter rest
Whole note
Whole rest